Solution of the Experimental Problem

(1) (Question (1) : 3 points)
Measure the dark I-V characteristic of the forward biased solar cell .
a. Draw a diagram of the electrical circuit you used.
b. Determine the values of β and I_o.

a.

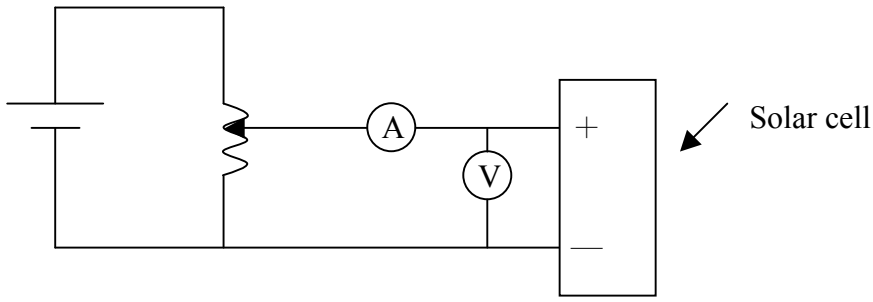

Circuit diagram

⊙Correct Circuit diagram (1 point)

b.

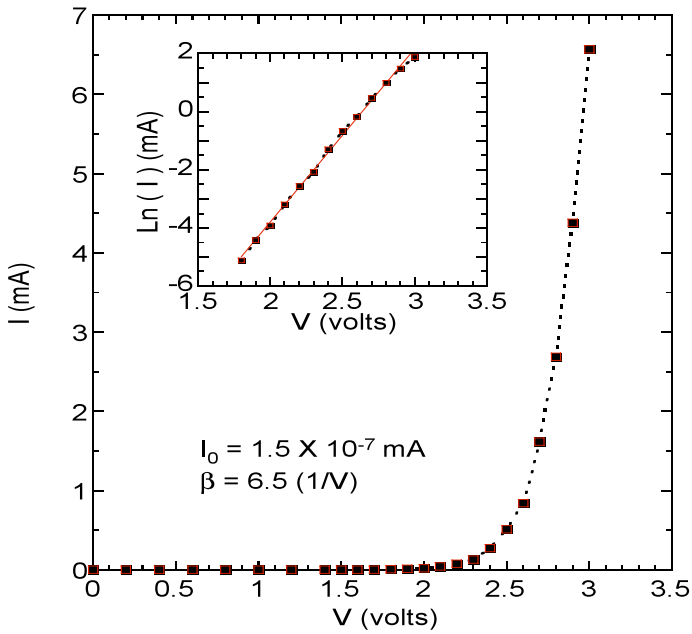

Determine the values β and I_o in the equation of dark current-voltage characteristic.

	I_0	β
1	$(\times\times\times)\times 10^{-\times}$	×××
2		
3		

$\overline{I_0} = \times\times\times \pm \times\times$

$\overline{\beta} = \times\times\times \pm \times\times$

⊙Correct I-V curve (1 point)

- Proper data table marked with variables and units (0.2 points)
- Properly choose the size of scales and units for abscissa and ordinate that bear relation to the accuracy and range of the experiment (0.3 points)
- Correct curve including correctly transform the I-V curve into linear curve (0.5 points)

⊙Correct value of β expressed in significant figures and with error ($\beta \pm \Delta\beta$)

($\beta = 3.0 \sim 8.0\ V^{-1}$) (0.5 points)

⊙Correct value of I_0 expressed in significant figures and with error ($I_0 \pm \Delta I_0$)

($I_0 = 1.3\times10^{-11} \sim 2.1\times10^{-9}$ A) or
($1.3\times10^{-8} \sim 2.1\times10^{-6}$ mA) (0.5 points)
$\ell n\, I_0 = -25 \sim -20$ (for A)
$\ell n\, I_0 = -18 \sim -13$ (for mA)

(2) (Question (2) : 7 points)
Measure the characteristics of the solar cell, without electrical bias under white light illumination. (Note: the distance between the light source and the solar cell box should be kept at 30 cm as shown in Fig. 5.)

a.

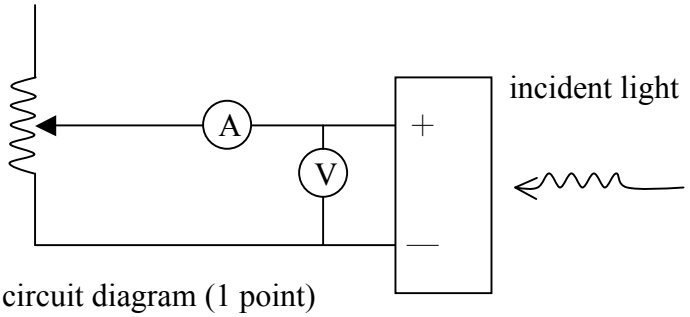

Draw the circuit used.

⊙Correct circuit diagram (1 point)

b. Measure the short-circuit current , $I_{sc.}$
(I_{sc} = ××) (2.0 mA ~ 4.5 mA)
⊙Correct I_{sc} value (0.5 points)

c. Measure the open-circuit voltage, V_{oc}.
⊙Correct V_{oc} value (0.5 points)

(V_{oc} = ××) (2.7 V ~ 3.2 V)

d.

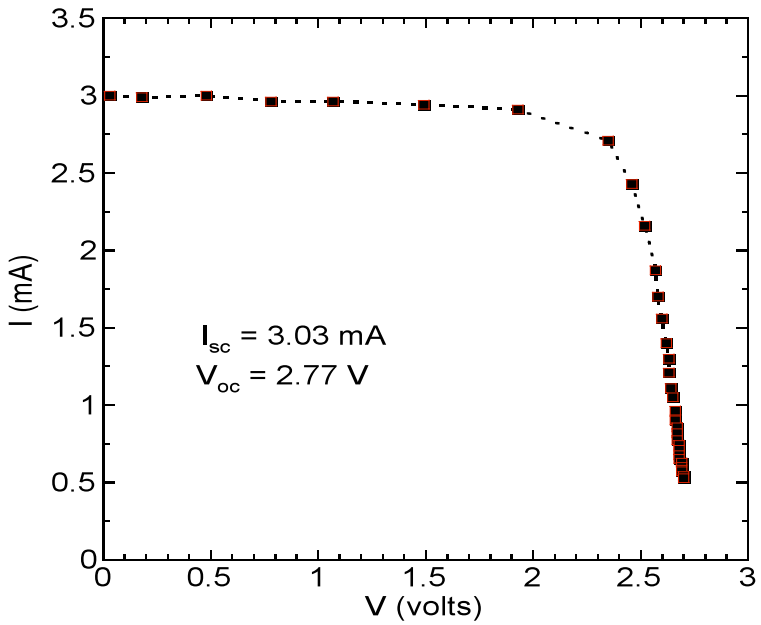

Measure the I vs. V relationship of the solar cell with varying load resistance and plot the I-V curve.

⊙Correctly measure the I, V data and properly plot the I-V curve (2 points)

- Proper data table marked with variables and units (0.2 points)
- Properly choose the size of scales and units for abscissa and ordinate that bear relation to the accuracy and range of the experiment (0.3 points)
- Correct I, V data and correct I-V curve (1.5 points)

e.

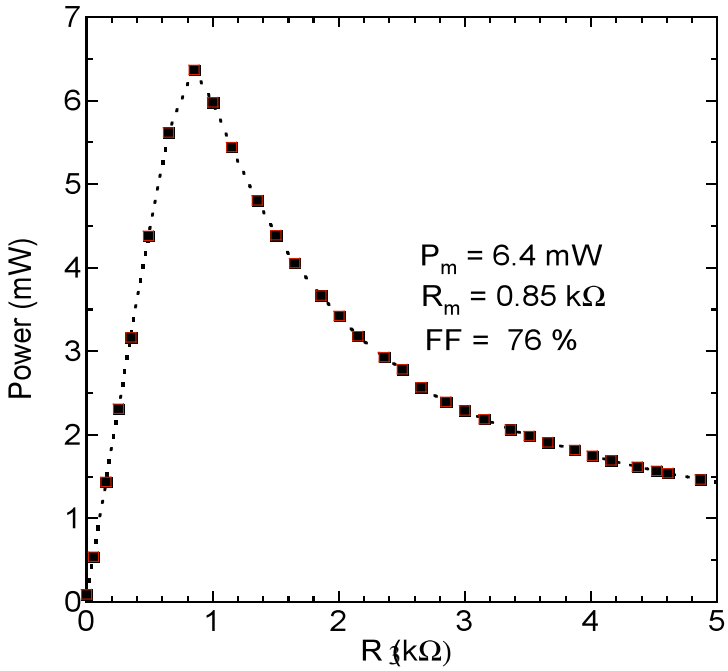

Determine the maximum output power of the solar cell.

	P_m (mW)	R_m (kΩ)	FF
1	××	×××	××%
2			
3			

⊙Accurate method of determining P_m (1 point)

⊙Correct P_m value $4.2\ \text{mW} < P_m < 9.0\ \text{mW}$ (1 point)

f. Determine the load resistance for the maximum output power.

⊙Correct load resistance for maximum output power

$0.6\ \text{k}\Omega < R < 1.3\ \text{k}\Omega$

(0.5 points)

g. Calculate the filling factor, $FF \equiv P_m/(I_{sc}V_{oc})$

⊙Correct estimation of the filling factor (FF)

62% < FF< 81% (0.5 points)

(3) (Question (3) : 3.0 points)

Assume that the solar cell can be modeled as a device consisting of an ideal current source (light-generated current source), an ideal diode, a shunt resistance R_{sh}, and a series resistance R_s,

a.

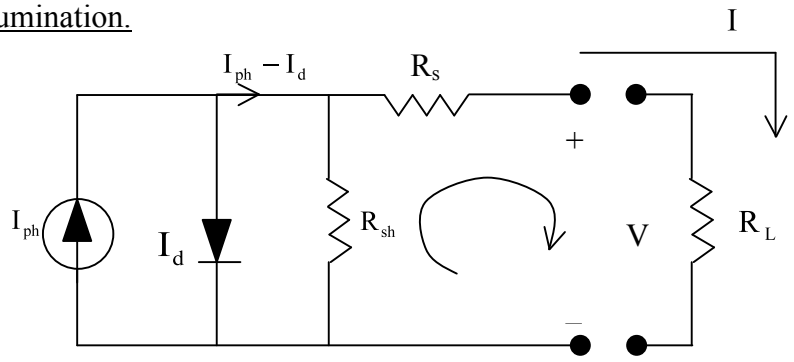

Draw a correct equivalent circuit diagram for the solar cell under light illumination.

⊙Correct circuit diagram (1.5 points)

b. Derive I-V relationship for the equivalent circuit.

Express the result in terms of R_{sh}, R_s, light generated current I_{ph}, and current passing through the diode I_d.

Applying Kirchhoff's loop rule, one obtain

$$IR_s + V - (I_{ph} - I_d - I)R_{sh} = 0$$

$$I(1+\frac{R_s}{R_{sh}}) = I_{ph} - \frac{V}{R_{sh}} - I_d .$$

⊙Correct equation (0.5 points)

c. Assuming that R_{sh} = infinity and R_s = 0 and can be neglected, find the I-V relationship and prove that it can be written in the form as given below:

$$V_{oc} = \beta^{-1}\ \ell n\ (\frac{I_{sc}}{I_0}+1),$$

where V_{oc} is the open-circuit voltage, I_{sc} is the short-circuit current, and I_0, β are constants.

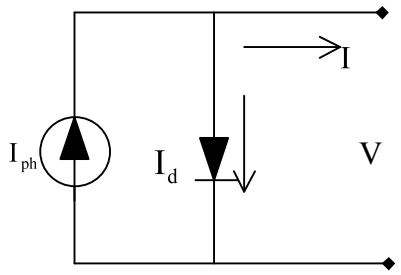

proof: with $R_s = 0$, R_{sh} = infinity, the equivalent circuit becomes

Hence $I = I_{ph} - I_d = I_{ph} - I_0(e^{\beta V} - 1)$

for close circuit $V = 0$ $\quad \therefore I_{ph} = I_{sc}$

for open circuit $I = 0$ $\quad \therefore I_{sc} - I_0(e^{\beta V_{oc}} - 1) = 0$

$$\therefore V_{oc} = \frac{1}{\beta}\ \ell n\ (\frac{I_{sc}}{I_0}+1)$$

⊙Correct proof of V_{oc} vs I_{sc} relation (1 point)

Partial credit may be given for appropriate intermediate results.

(4) (Question (4) : 4 points)
Find effects of irradiance.

a.

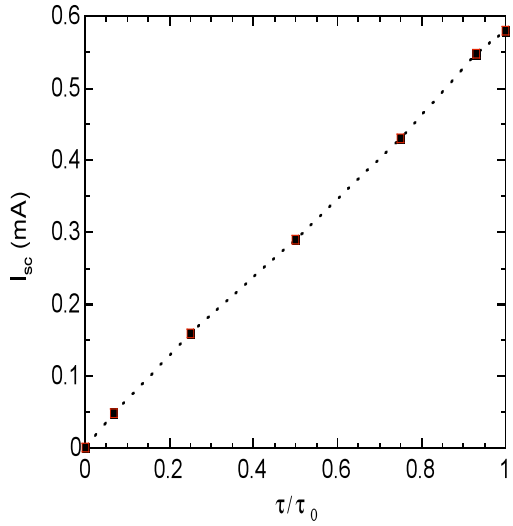

Measure and plot the I_{sc} vs. relative light intensity curve, and determine the approximate functional relationship between I_{sc} and the relative light intensity.

($\mathcal{I}_0$ is the light intensity when the axes of the two polarizers are parallel)

⊙Correct usage of polarizers and filters to change the illumination light intensity (1 point)

(Because polarizers are less effective for light with wavelength shorter than that of yellow light as mentioned in the description of "Equipments and Materials", in order to obtain correct relative scale of irradiance, the yellow filter should be used with polarizers)

⊙Correct measurement of I_{sc} and determination of the relationship between I_{sc} and light intensity, including proper plotting of the relationship and knowing how to apply Malus's law. (1.5 points)

(I_{sc} is approximately proportional to light intensity: $I_{sc} = A\ \mathcal{I}/\mathcal{I}_0$)

b.

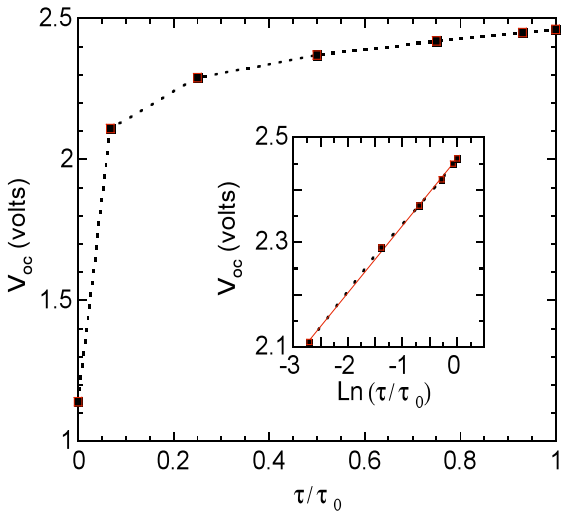

<u>Measure and plot the V_{oc} vs. relative light intensity curve, and determine the approximate functional relationship between V_{oc} and the relative light intensity.</u>

$\mathcal{I}/\mathcal{I}_0$	I_{sc} (mA)	V_{oc} (volts)
1	×××	×××
0.93		
0.75		
0.50		
0.25		
0.067		
0.00		

⊙Correct measurement of V_{oc} and determination of the relationship between V_{oc} and light intensity including proper plotting of the relationship. (1.5 points)

$$(V_{oc} = A\,\ell n\,(\mathcal{I}/\mathcal{I}_0) + B \quad \text{or} \quad V_{oc} = A' \log (\mathcal{I}/\mathcal{I}_0) + B')$$

(5) (Question (5) : 3.0 points)
Find the wavelength response of solar cell under different irradiance.

a.

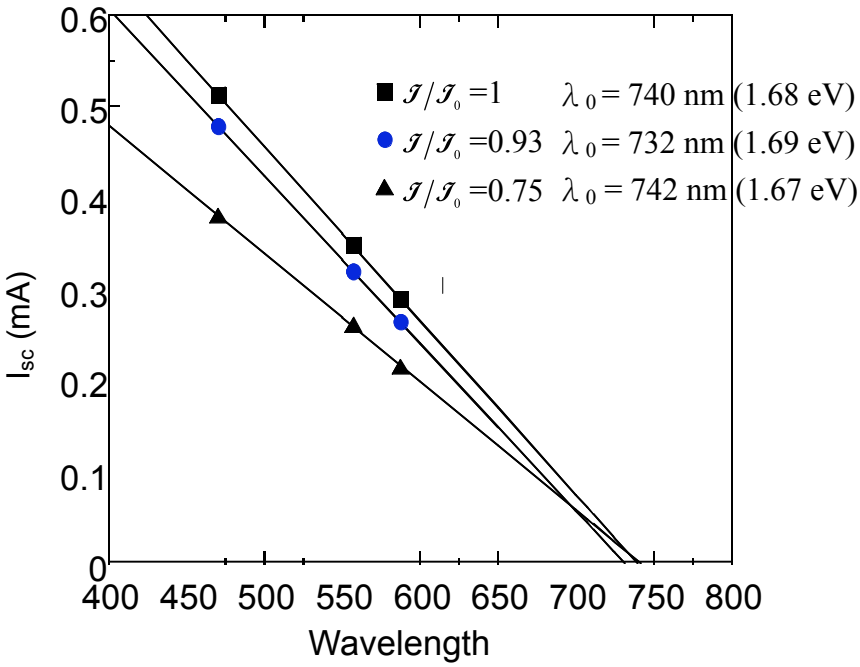

Measure and plot the I_{sc} vs. different cut-off wavelengths using the three optical filters.

$\mathcal{I}/\mathcal{I}_0$	Red: I_{sc}(mA)	Orange: I_{sc}(mA)	Yellow: I_{sc}(mA)
1	×××	×××	×××
0.93			
0.75			

⊙Correct measurement of the short – circuit current of the solar cell under different optical filters and illuminating intensities (1.5 points)

b. Estimate the longest wavelength for which the solar cell can function properly.

⊙Correctly analyzing the longest response wavelength (1 point) (730 ~770 nm)

c. Infer which semiconductor material the solar cell is made of. (Hint: the band gaps for commonly used semiconductors are InAs: 0.36 eV, Ge: 0.67 eV, Si: 1.1 eV, amorphous Si(a-Si : H): 1.7 eV, GaN: 3.5 eV)

⊙Correctly inferring the semiconductor material that the solar cell is made of (0.5 points) (a-Si : H)